Units of Length Activities

I love measuring things! But sometimes… I get it a bit wrong. Can you figure out which one of these measurements are DEFINITELY wrong.

(Hint Hint: Take a close look at the units of length)

50 metres

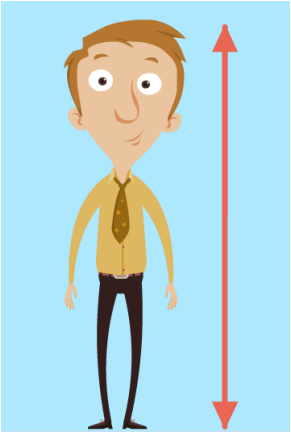

10 metres

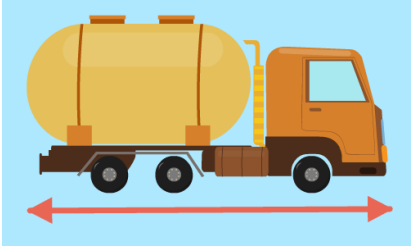

200 cm

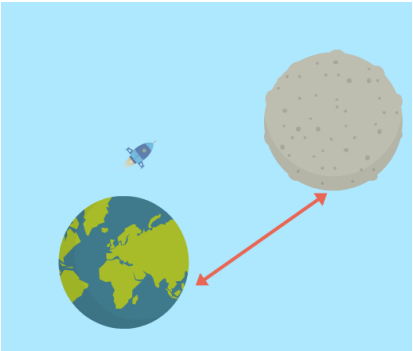

15 cm

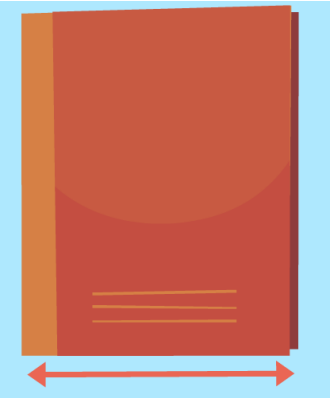

2000 km

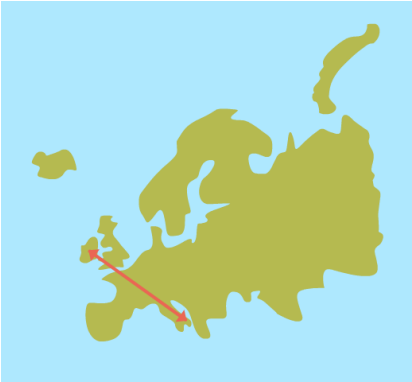

100 m

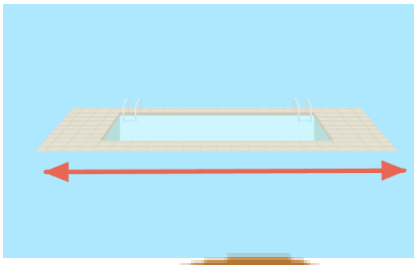

10 km

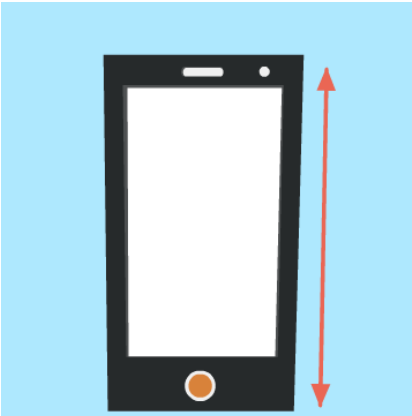

20m

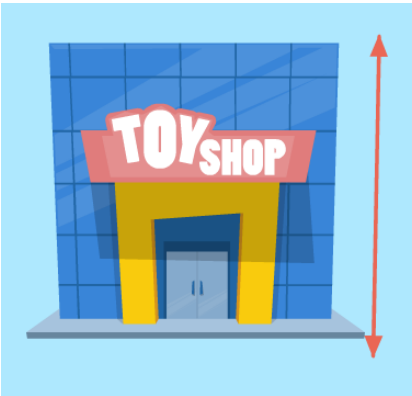

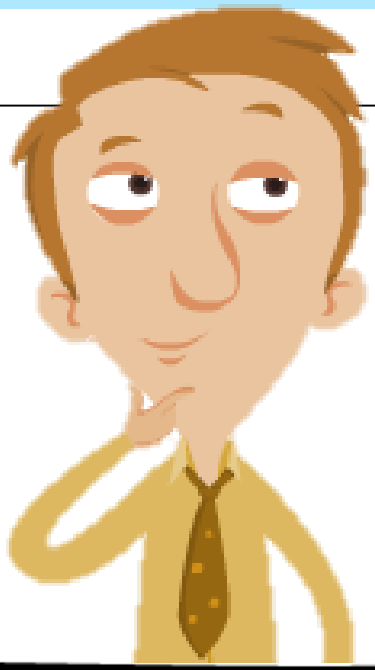